# KS2 Problem Solving Questions

Monday 27th March 2017

**1**

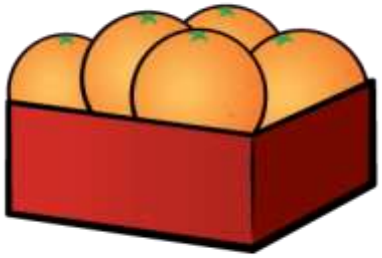

Nimesh has 60 boxes of oranges.

Each box contains 25 oranges.

Nimesh sells 800 oranges.

He packs the remaining oranges into boxes of 50

How many boxes does he pack?

**2** A loaf of bread costs the same as 3 apples.

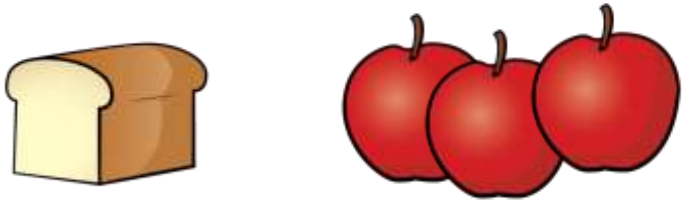

Millie buys 3 loaves of bread and 5 apples for £5.60

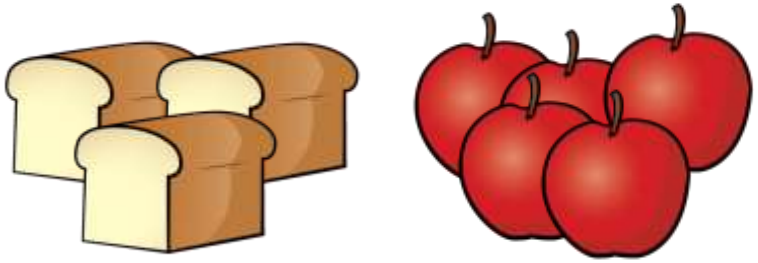

How much does each item cost?

MathsHUBS White Rose